Practice problems on S_N1/S_N2 reactions - **Answers**

1. Predict which of each pair of the following reactions will proceed at a higher rate. Provide a brief explanation.

a) $SCN^- + CH_3CH_2Br \xrightarrow{H_2O / C_2H_5OH\ 50\%} CH_3CH_2SCN + Br^-$ Stronger nucleophile

$SCN^- + CH_3CH_2Br \xrightarrow{H_2O / C_2H_5OH\ 50\%} CH_3CH_2NCS + Br^-$

b) $CH_3CH_2CH(CH_3)CH_2Br + SH^- \longrightarrow CH_3CH_2CH(CH_3)CH_2SH + Br^-$

$CH_3CH_2CH_2CH_2Br + SH^- \longrightarrow CH_3CH_2CH_2CH_2SH + Br^-$ Less steric hindrance

c) $(CH_3)_2CHBr + NH_3 \xrightarrow{CH_3OH} (CH_3)_2CH\overset{+}{N}H_3Br^-$

$CH_3CH_2CH_2Br + NH_3 \xrightarrow{CH_3OH} CH_3CH_2CH_2NH_3^+Br^-$ Less steric hindrance

d) $CH_3Br + (CH_3)_3N \xrightarrow{DMF} (CH_3)_4N^+Br^-$ Stronger nucleophile

$CH_3Br + (CH_3)_3P \xrightarrow{DMF} (CH_3)_4P^+Br^-$

e) $(CH_3)_2CHCH_2Cl + N_3^- \xrightarrow{C_2H_5OH} (CH_3)_2CHCH_2N_3 + Cl^-$

$(CH_3)_2CHCH_2I + N_3^- \xrightarrow{C_2H_5OH} (CH_3)_2CHCH_2N_3 + I^-$ Better leaving group

f) $CH_3I + {}^-OH \xrightarrow{H_2O / r.t.} CH_3OH + I^-$ Stronger nucleophile

$CH_3I + {}^-O_2CCH_3 \xrightarrow{H_2O / r.t.} H_3CO_2CCH_3 + I^-$

g) $(CH_3)_3CBr \xrightarrow{H_2O,\ \Delta} (CH_3)_3COH + HBr$ More stable carbocation

$(CH_3)_2CHBr \xrightarrow{H_2O,\ \Delta} (CH_3)_2CHOH + HBr$

h) $^{\ominus}OCH_2CH_2Cl \longrightarrow$ 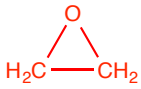

Lower energy transition state

$^-OCH_2CH_2CH_2Cl \longrightarrow$ 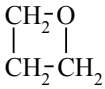

i) $CH_3CH_2Br + CN^- \xrightarrow{CH_3OH,\ solvent} CH_3CH_2CN + Br^-$

$CH_3CH_2Br + {}^{\ominus}CN \xrightarrow{(CH_3)_2NCHO\ (DMF),\ solvent} CH_3CH_2CN + {}^{\ominus}Br$ Better solvent for S_N2 reactions

j) $CH_3CO_2^{\ominus} +$ 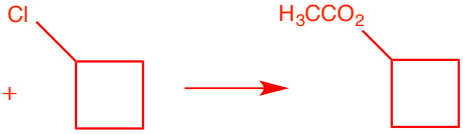

$+ Cl^{\ominus}$ Weaker bonds

$CH_3CO_2^{\ominus} +$ 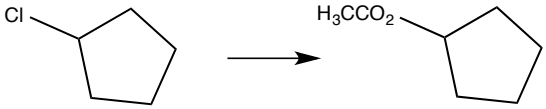

$+ Cl^{\ominus}$

k) $N_3^{\ominus} + (CH_3)_2CHCH_2Br \xrightarrow{C_2H_5OH} (CH_3)_2CHCH_2Br + Br^{\ominus}$ Stronger nucleophile

$C_6H_5S^- + (CH_3)_2CHCH_2Br \xrightarrow{C_2H_5OH} (CH_3)_2CHCH_2SC_6H_5 + Br^-$