Chemistry 344: Spectroscopy and Spectrometry Problem Set 3

Name (print): _____

TA Name (print): _____

I. The NMR spectra of *p*-nitrobenzyl alcohol are provided below.

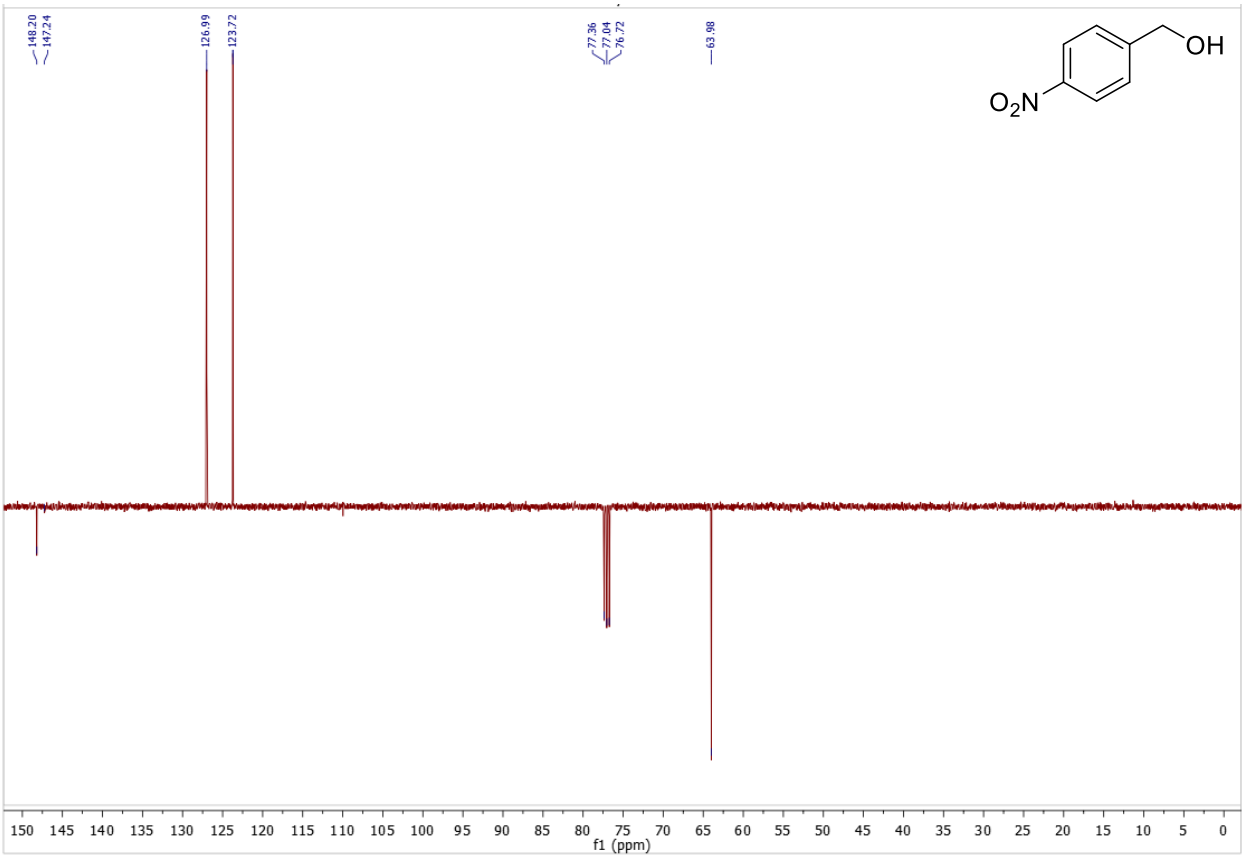

A. In the ^{13}C-NMR APT spectrum, assign the hybridization of the ^{13}C-atoms in *p*-nitrobenzyl alcohol responsible for each signal. Identify any key functional group signals and label each ^{13}C-atom signal with the number of H-atoms attached.

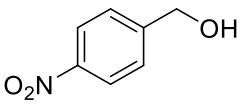

B. Predict the ^{1}H-NMR chemical shift for each ^{1}H-atom in the molecule using empirical (Curphy-Morrison) parameters.

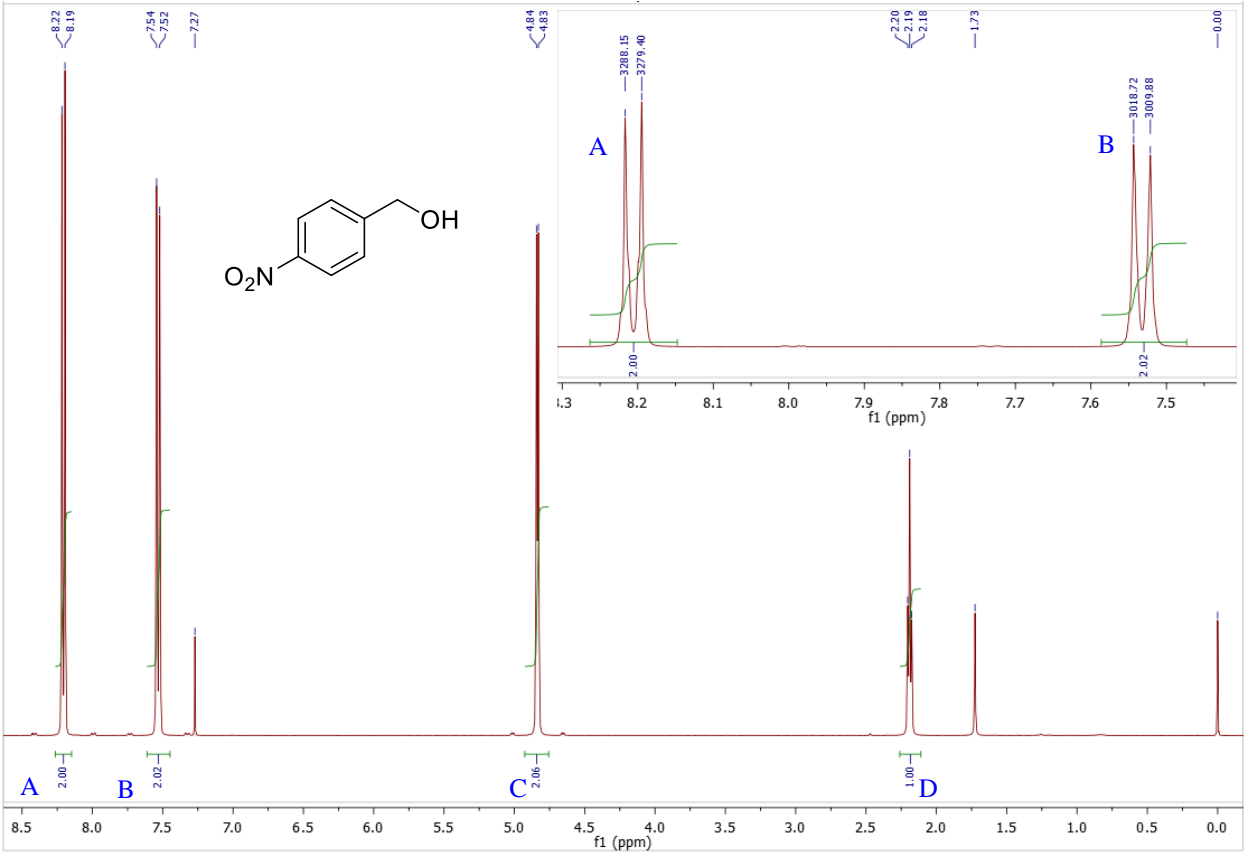

C. Assign the ^{1}H-atoms in the molecule to their corresponding signals in the ^{1}H-NMR spectrum.

D. How well do the Curphy-Morrison parameters predict the observed ^{1}H-NMR chemical shifts?

E. Rationalize the intense deshielding and resultant downfield shift of the ^{1}H-atoms attached *ortho* to the nitro group by providing a series of resonance structures. *For all resonance structures in Chem 344,* ***you must properly show all lone pairs and formal charges***.

II. The three ^{1}H-NMR spectra below from 7.0 – 7.7 ppm correspond to three bromochlorobenzenes; identify each molecule and assign the ^{1}H-atoms to their corresponding signals.

A.

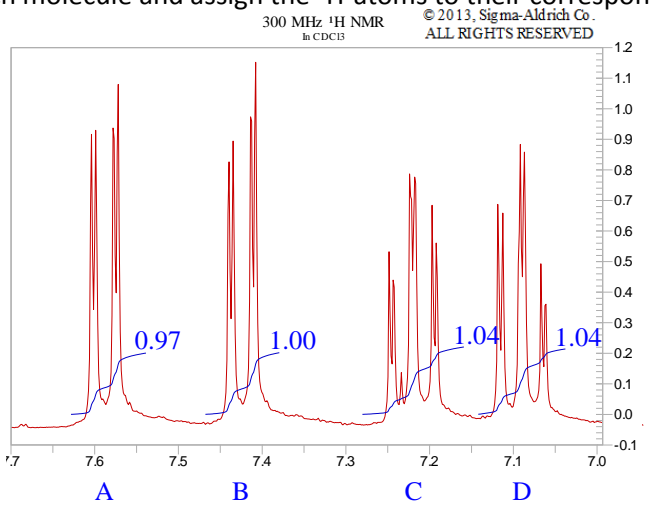

B.

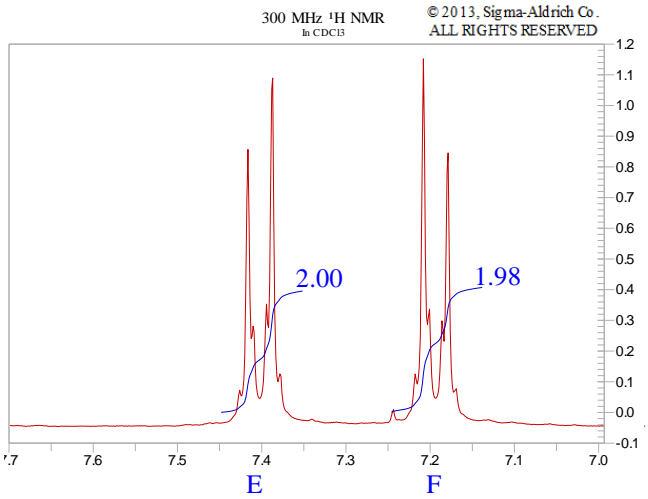

C.

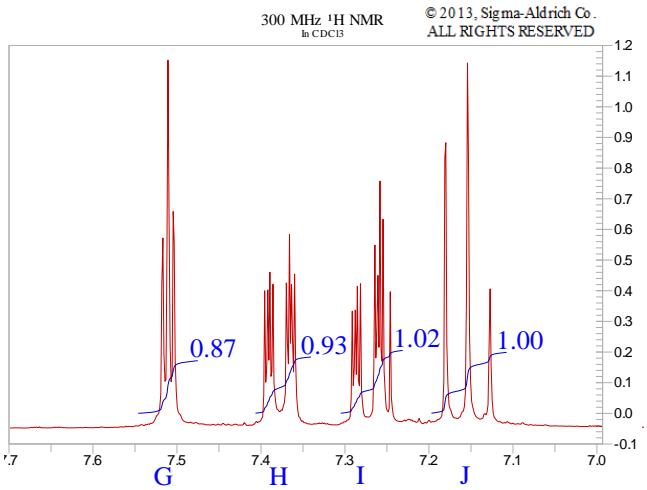

III. For the IR, ^{1}H-NMR and ^{13}C-NMR spectra shown below for C_7H_4BrN, analyze the structure and each of the spectra as instructed.

A. What is the unsaturation number (**U**) or index of hydrogen deficiency (**IHD**)? What does this indicate about which functional groups are possible for this molecule?

$$U = IHD = \frac{2C + 2 + N - H - X}{2}$$

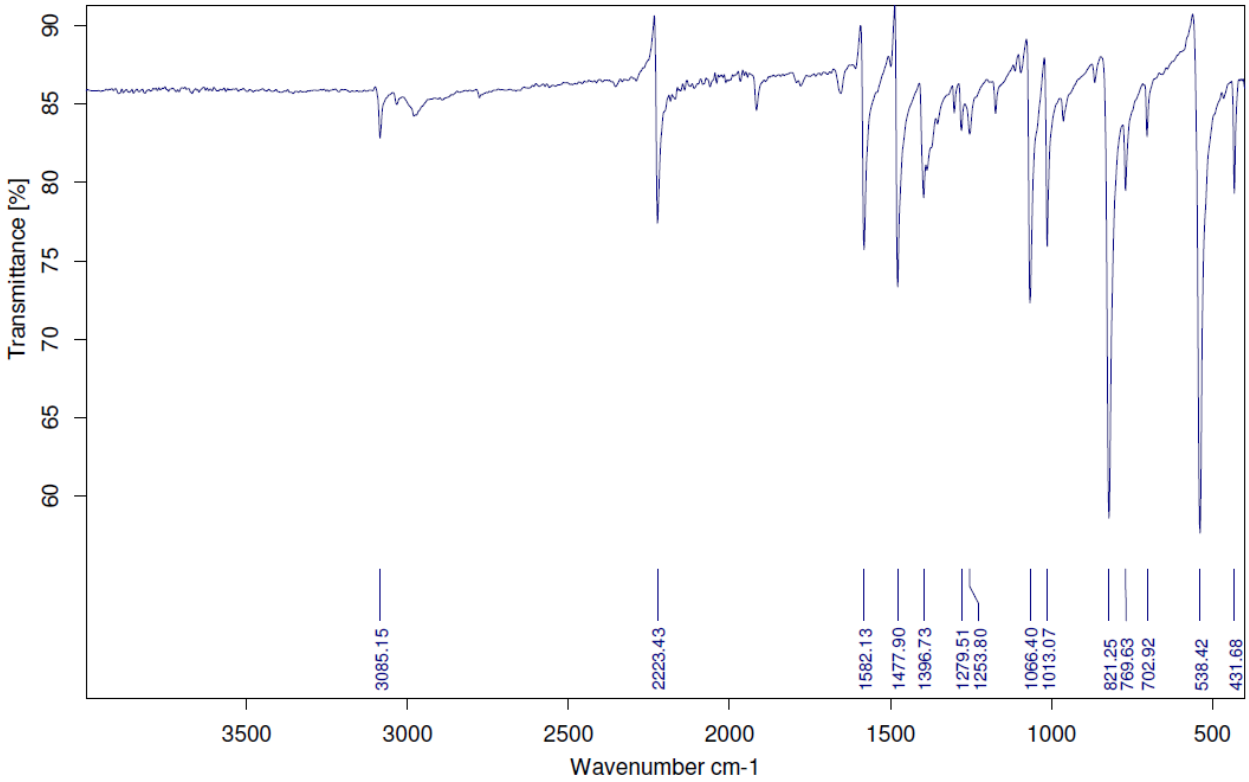

B. The IR spectrum of C_7H_4BrN is provided below; identify any key absorptions that will assist in the determination of its structure.

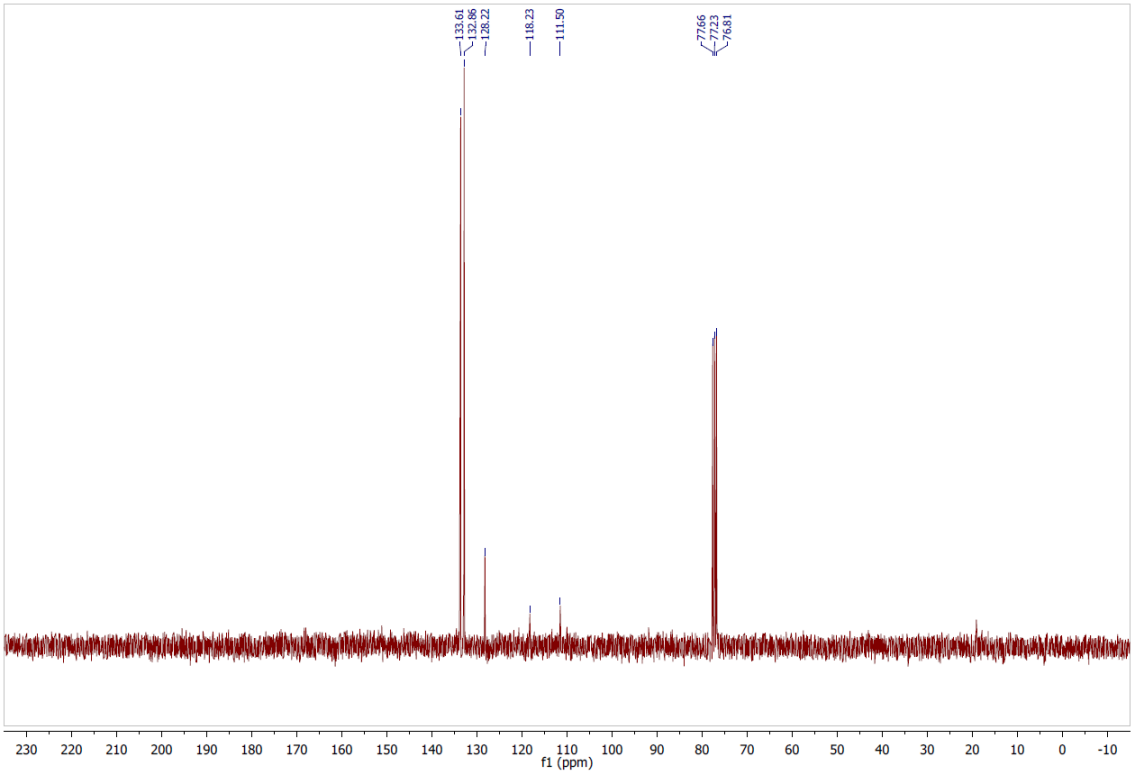

C. The ^{13}C-NMR spectrum of C_7H_4BrN is provided below; identify the hybridization and likely functional group identity of each ^{13}C-atom signal. Explain why the signals at 133.61 and 132.86 ppm are so intense and what that indicates about the structure.

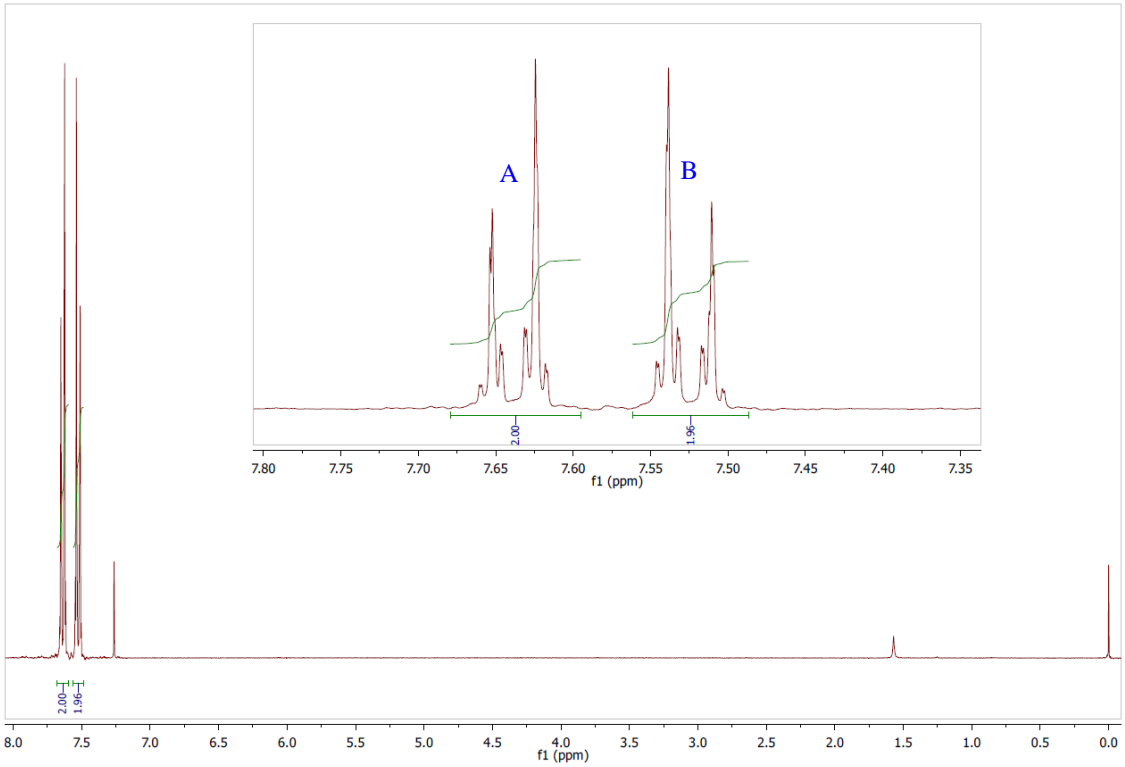

D. The ^{1}H-NMR spectrum of C_7H_4BrN is provided below; determine the structure. Assign each of the ^{1}H-atoms in the molecule to a signal on the spectrum using the key provided.

IV.

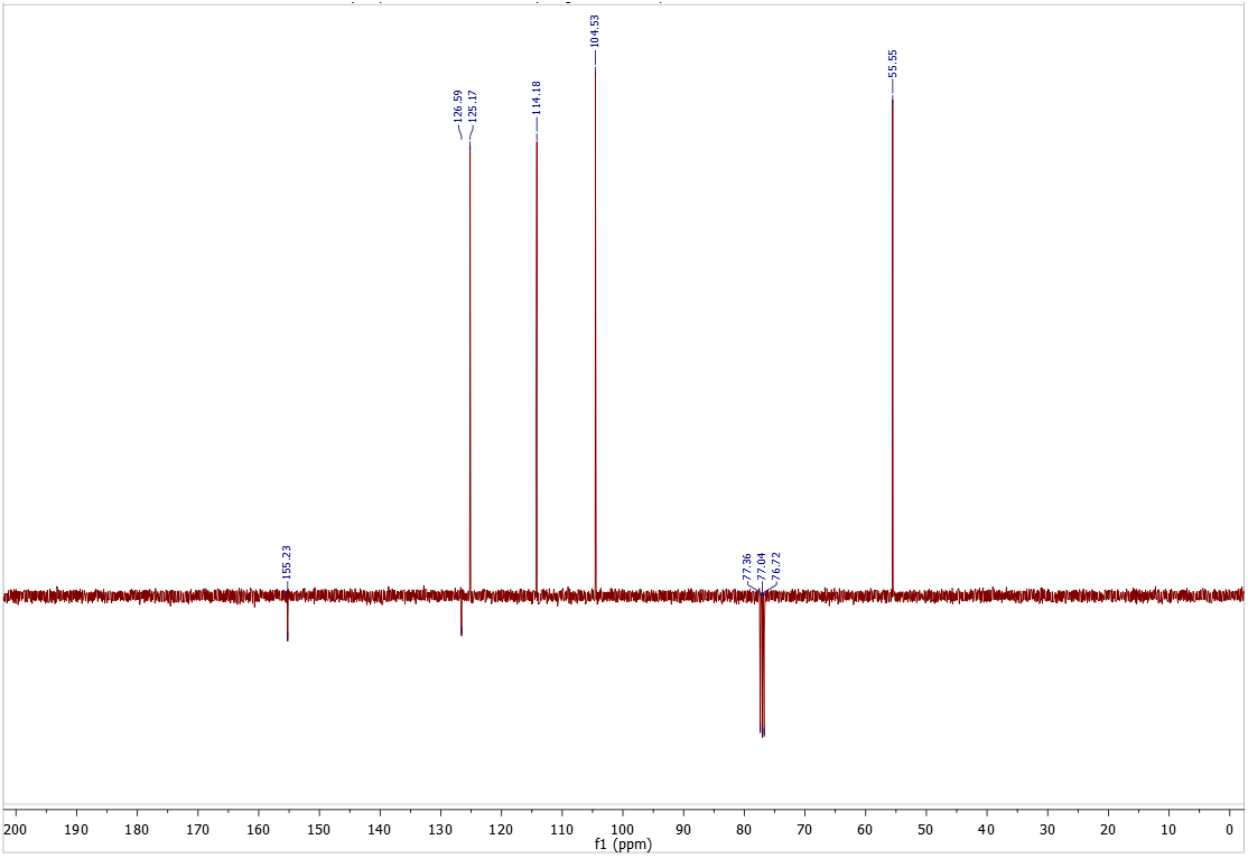

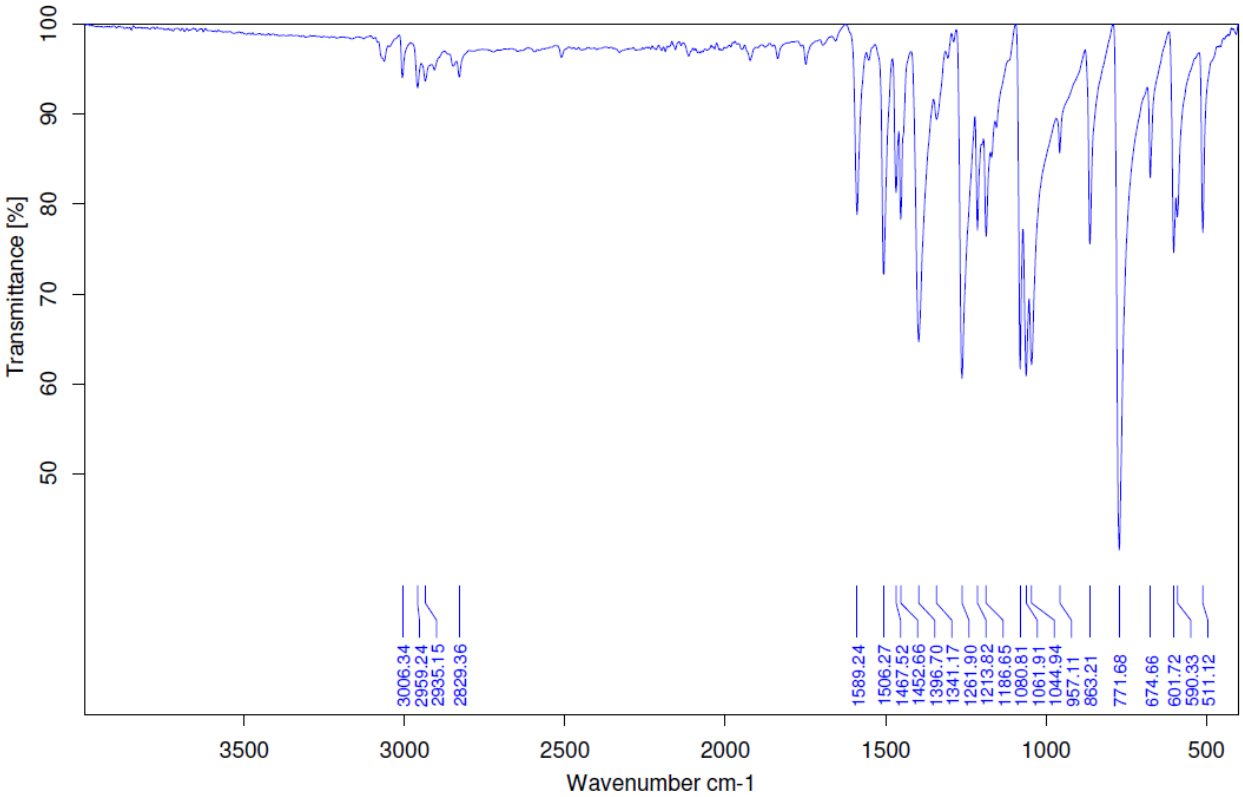

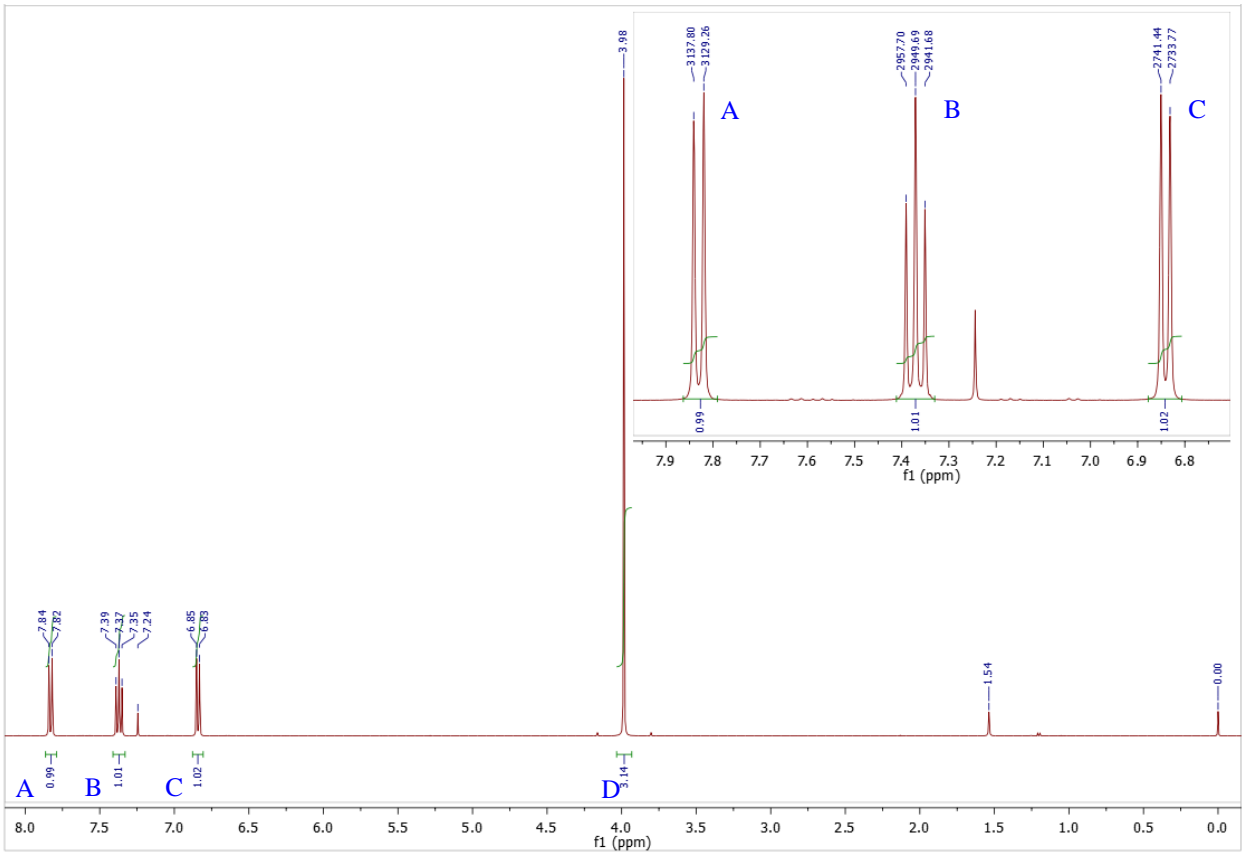

Determine the structure of the molecule with formula $C_{12}H_{12}O_2$ that corresponds to the spectra shown below. *Fully analyze each spectrum.*

V.

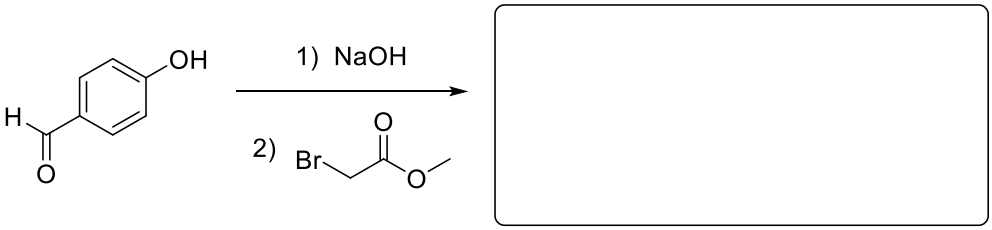

The subsequent IR, EI-Mass, ^{1}H-NMR and ^{13}C-NMR spectra were obtained from the product of an S_N2 reaction of 4-hydroxybenzaldehyde and methyl bromoacetate. Predict the product, determine its structure and fully analyze the spectra.

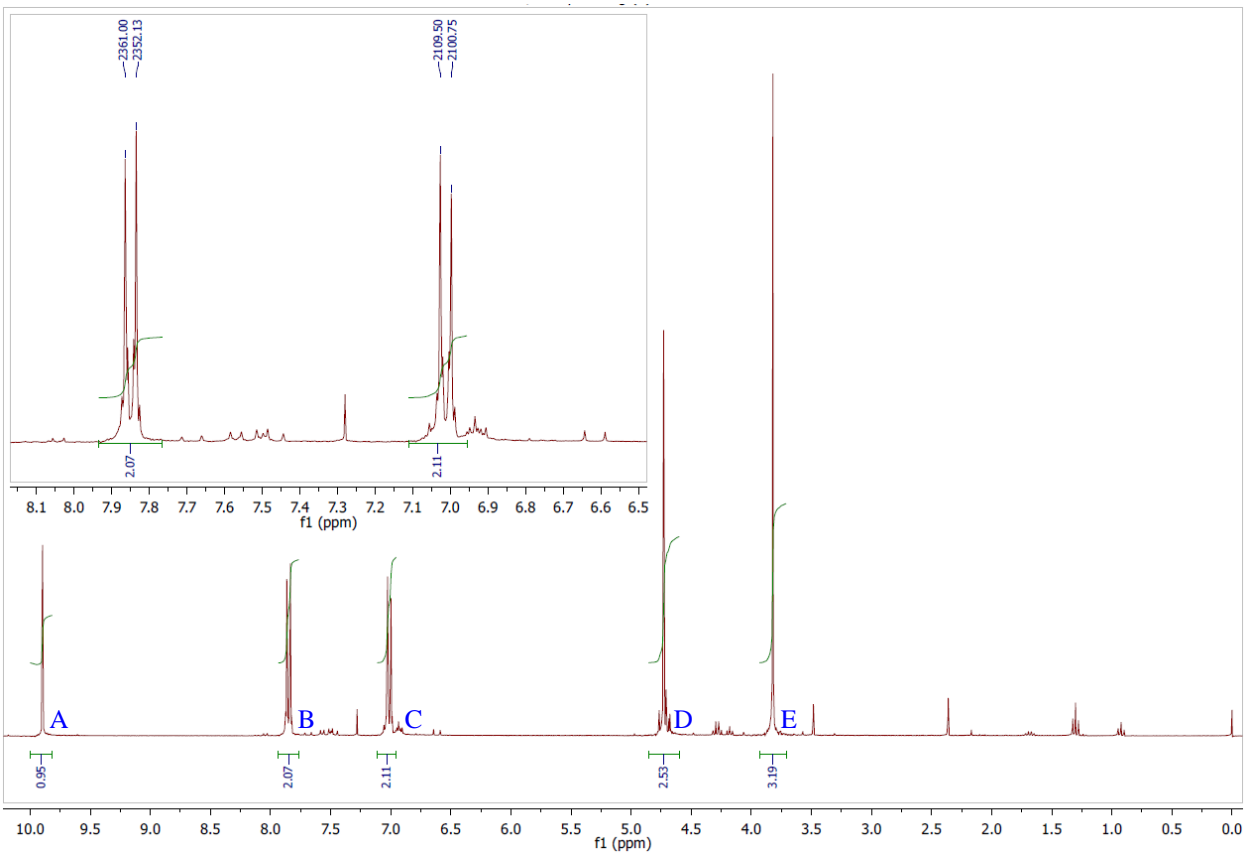

A. Predict the structure of the product and the ^{1}H-NMR chemical shifts of its ^{1}H-atoms using either empirical parameters or a series of resonance structures.

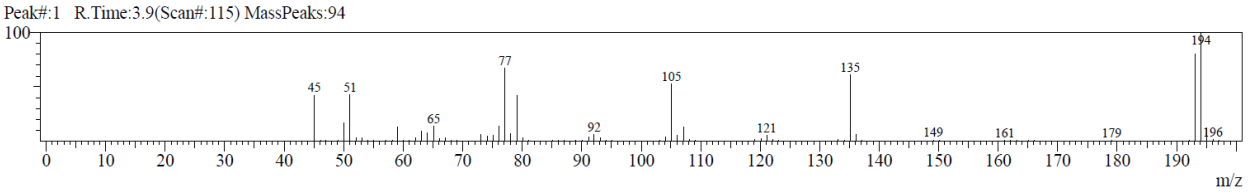

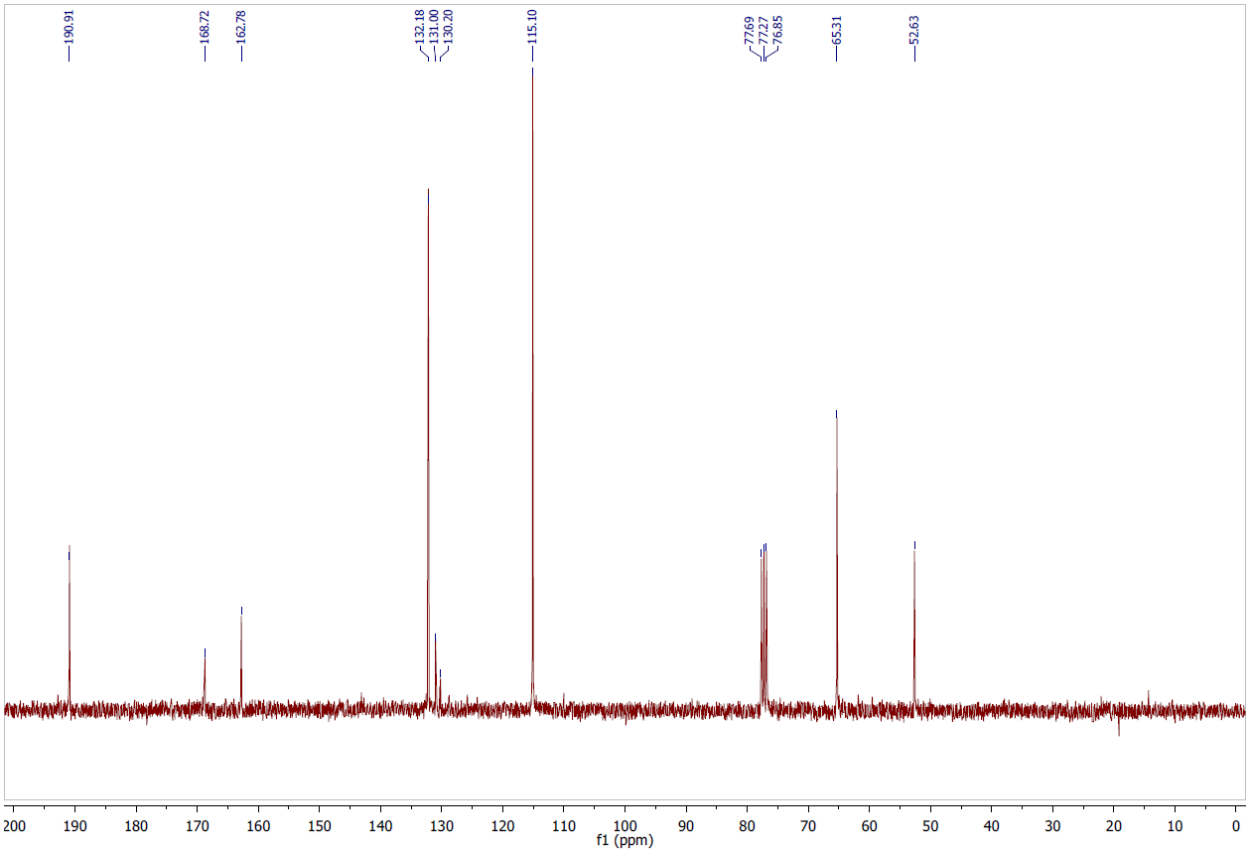

B. The ^{1}H-NMR spectrum contains a number of impurities. What evidence is present of an ethyl ester or propyl ester impurity?

190.91
168.72
162.78
132.18
131.00
130.20
115.10
77.69
77.27
76.85
65.31
52.63
200 190 180 170 160 150 140 130 120 110 100 90 80 70 60 50 40 30 20 10 0
f1 (ppm)

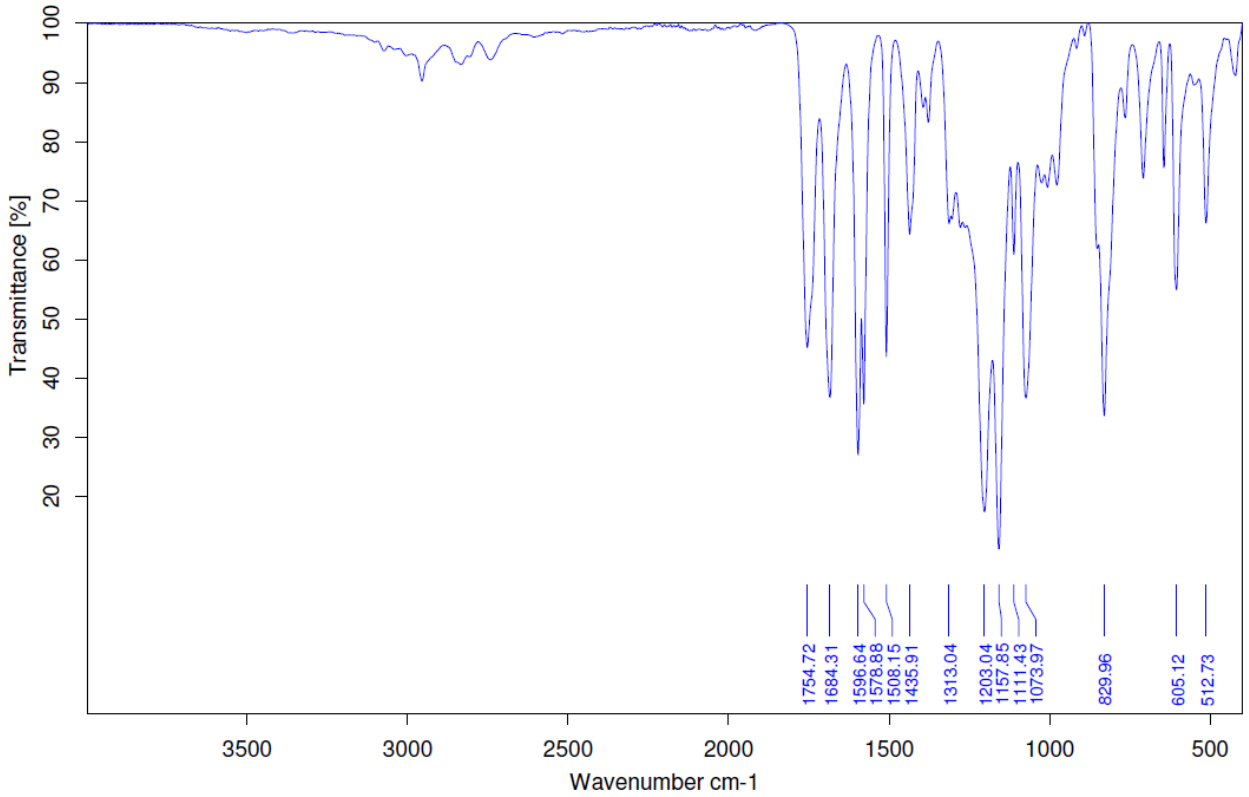
Transmittance [%]
100 90 80 70 60 50 40 30 20
1754.72
1684.31
1596.64
1578.88
1508.15
1435.91
1313.04
1203.04
1157.85
1111.43
1073.97
829.96
605.12
512.73
3500 3000 2500 2000 1500 1000 500
Wavenumber cm-1

VI.

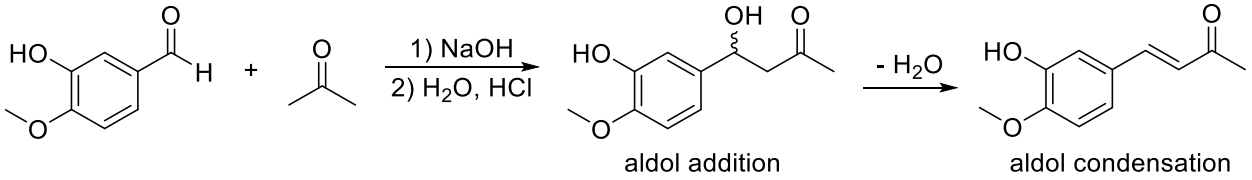

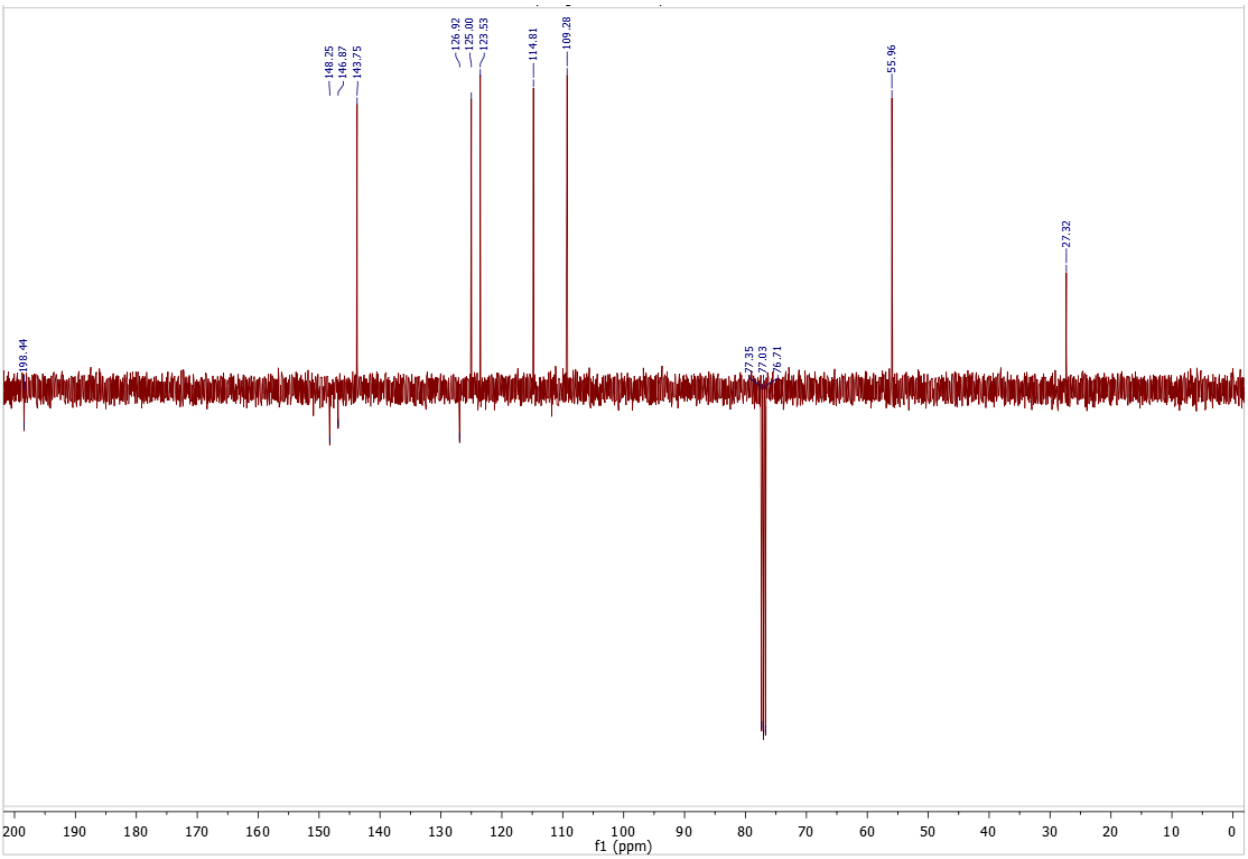

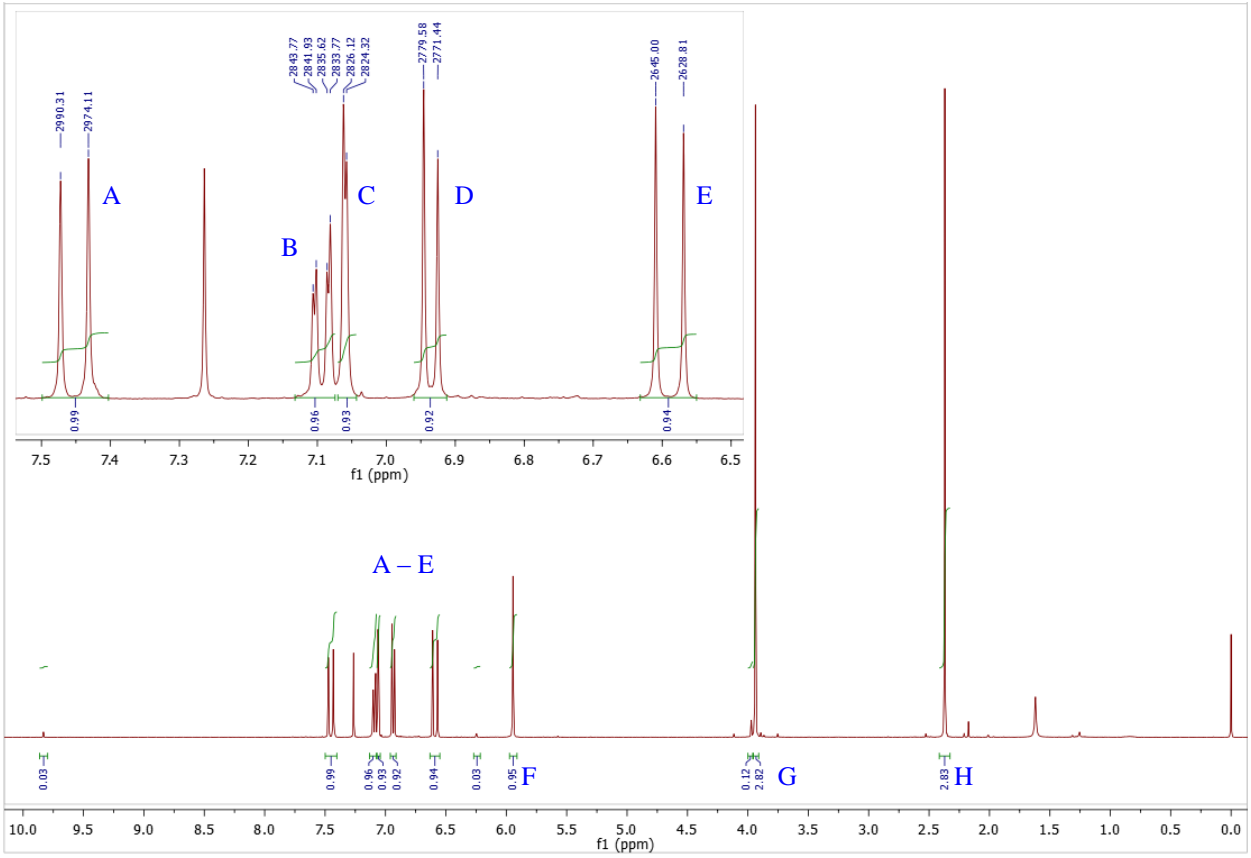

Vanillin and acetone were reacted in basic aqueous conditions. Reactions such as these can lead to aldol addition or condensation products depending on the aldehyde and ketone chosen, the concentration of the base used, and the temperature of the reaction. Use the subsequent spectra to determine the outcome of the reaction.

2990.31
2974.11
2843.77
2841.93
2835.62
2833.77
2826.12
2824.32
2779.58
2771.44
2645.00
2628.81
A
B
C
D
E
0.99
0.96
0.93
0.92
0.94
7.5 7.4 7.3 7.2 7.1 7.0 6.9 6.8 6.7 6.6 6.5
f1 (ppm)
A – E
0.03
0.99
0.96
0.93
0.92
0.94
0.03
0.95
F
0.12
2.82
G
2.83
H
10.0 9.5 9.0 8.5 8.0 7.5 7.0 6.5 6.0 5.5 5.0 4.5 4.0 3.5 3.0 2.5 2.0 1.5 1.0 0.5 0.0
f1 (ppm)

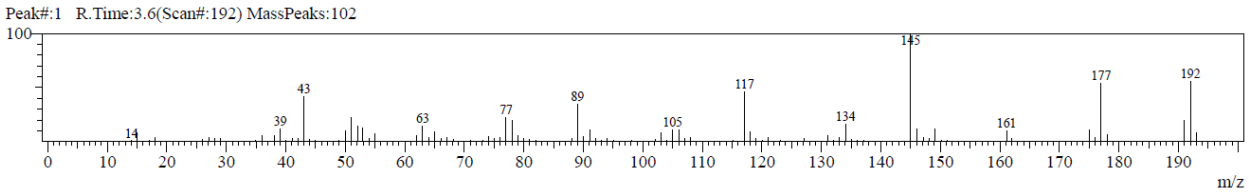
Peak#:1 R.Time:3.6(Scan#:192) MassPeaks:102
100
14
39
43
63
77
89
105
117
134
145
161
177
192
0 10 20 30 40 50 60 70 80 90 100 110 120 130 140 150 160 170 180 190
m/z

VII.

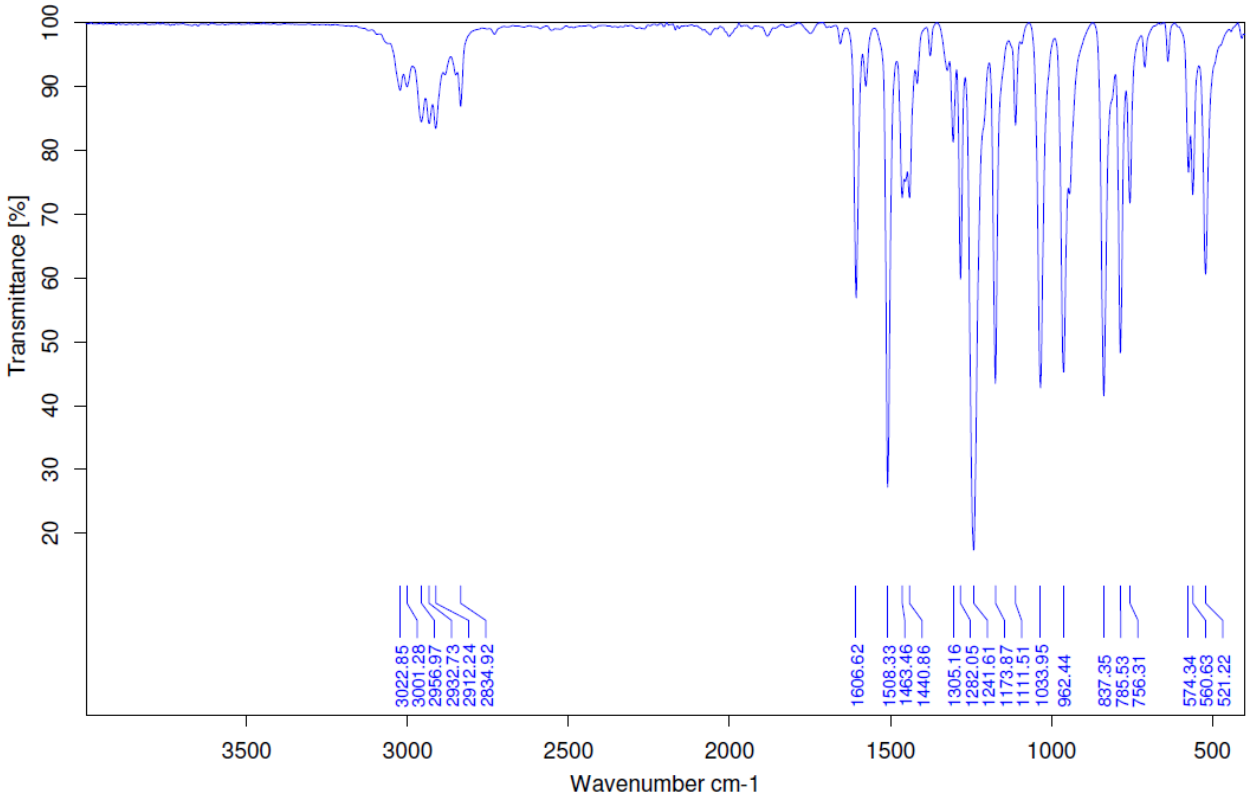

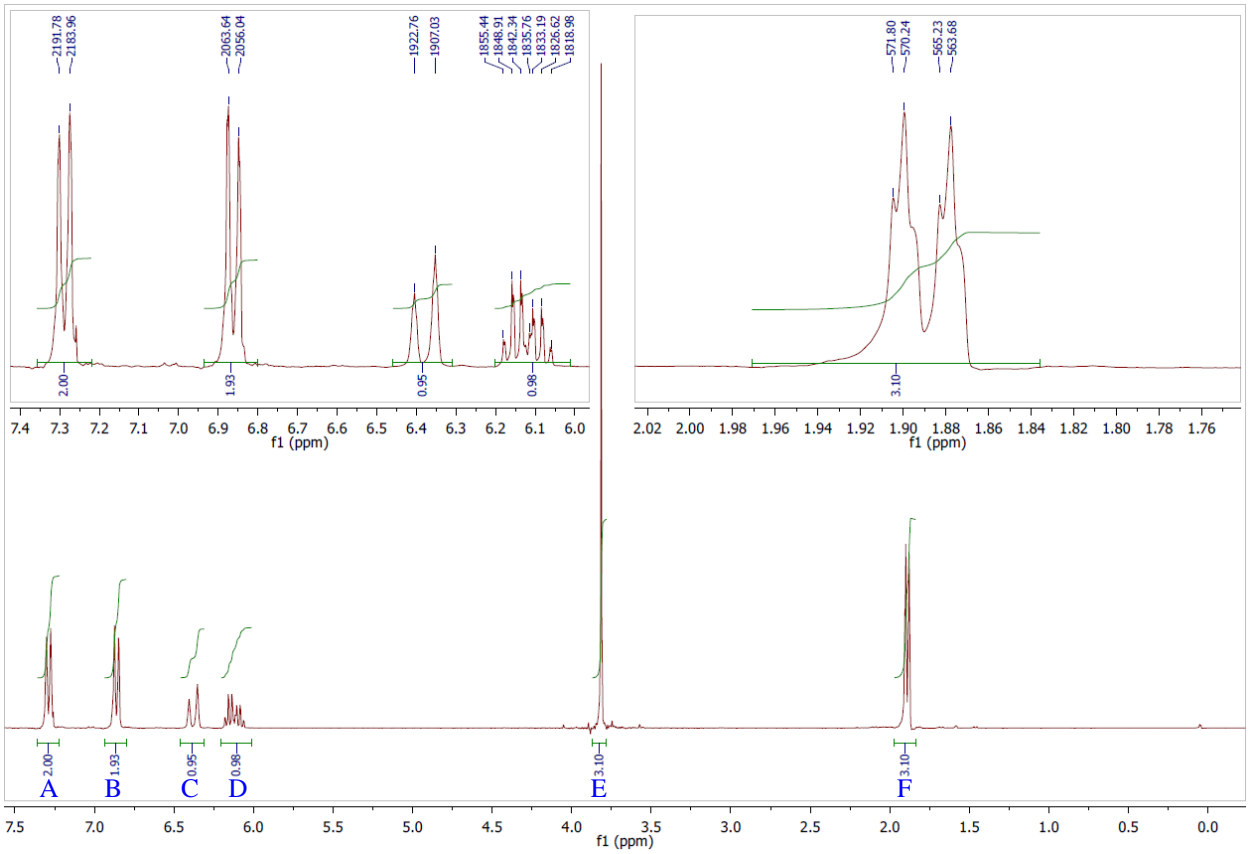

Determine the structure of the molecule with formula $C_{10}H_{12}O$ that corresponds to the spectra shown below. Fully analyze each spectrum.

2191.78
2183.96
2063.64
2056.04
1922.76
1907.03
1855.44
1846.91
1842.34
1835.76
1833.19
1826.62
1818.98
571.80
570.24
565.23
563.68
2.00
1.93
0.95
0.98
3.10
f1 (ppm)
A
B
C
D
E
F

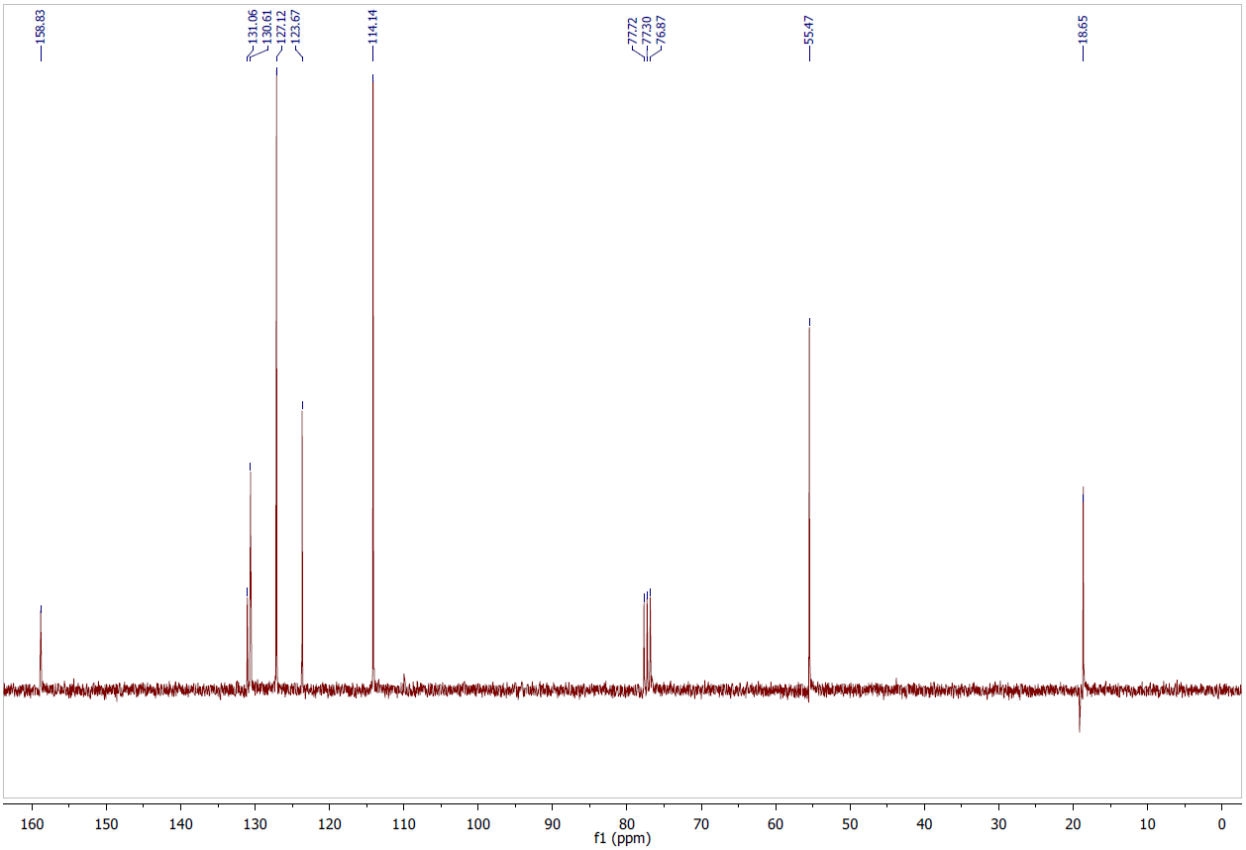
158.83
131.06
130.61
127.12
123.67
114.14
77.72
77.30
76.87
55.47
18.65
160 150 140 130 120 110 100 90 80 70 60 50 40 30 20 10 0
f1 (ppm)

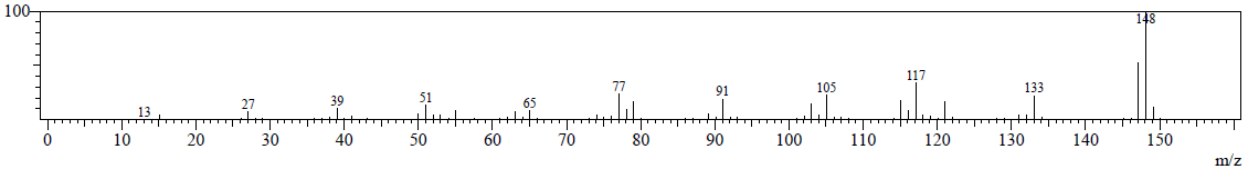
100
13
27
39
51
65
77
91
105
117
133
148
0 10 20 30 40 50 60 70 80 90 100 110 120 130 140 150
m/z

VIII.

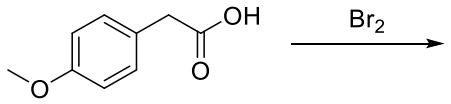

In an electrophilic aromatic substitution, 4-methoxyphenylacetic acid reacts with bromine without the need for a catalyst. Use the ^{1}H-NMR and ^{13}C-NMR spectra that follow to determine the identity of the major product of the reaction. Assign the ^{1}H-NMR and ^{13}C-NMR spectra.

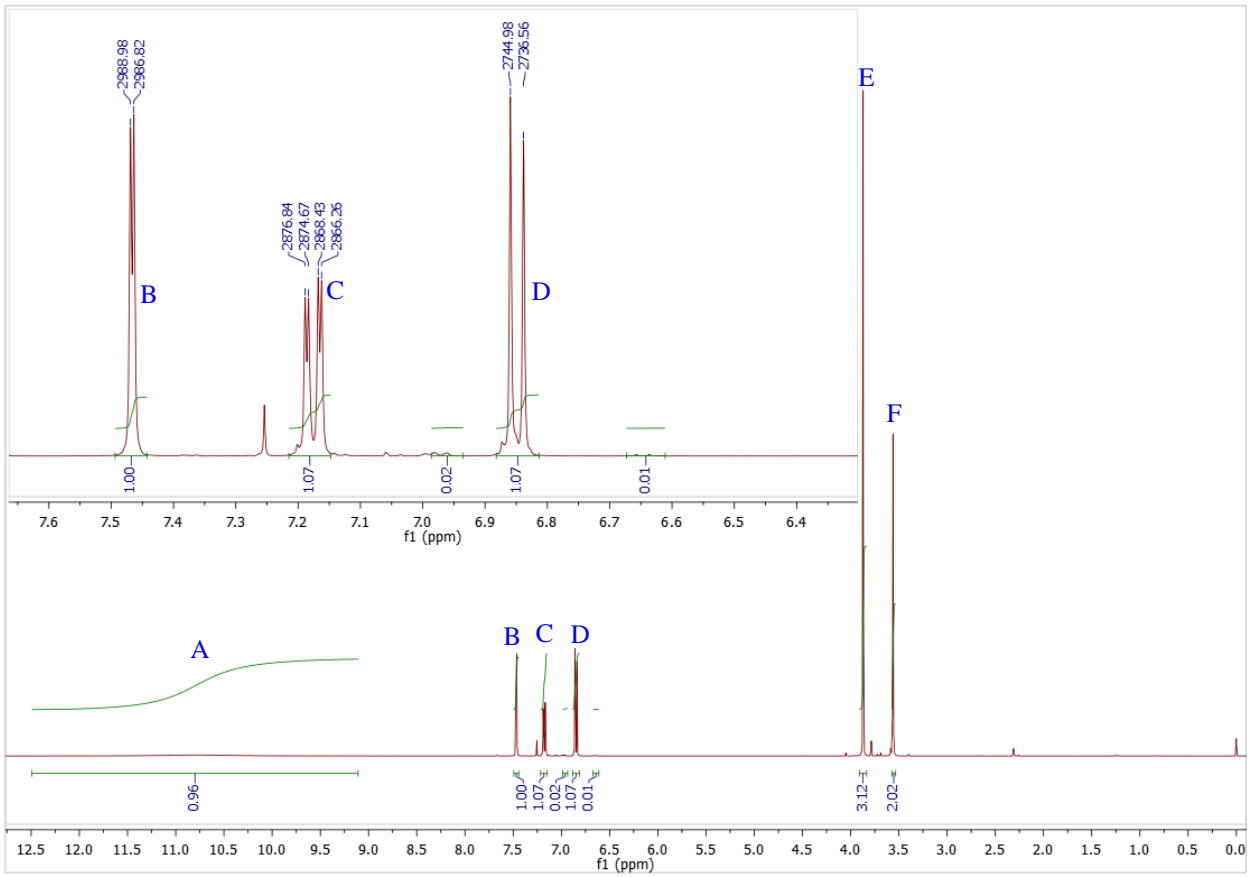

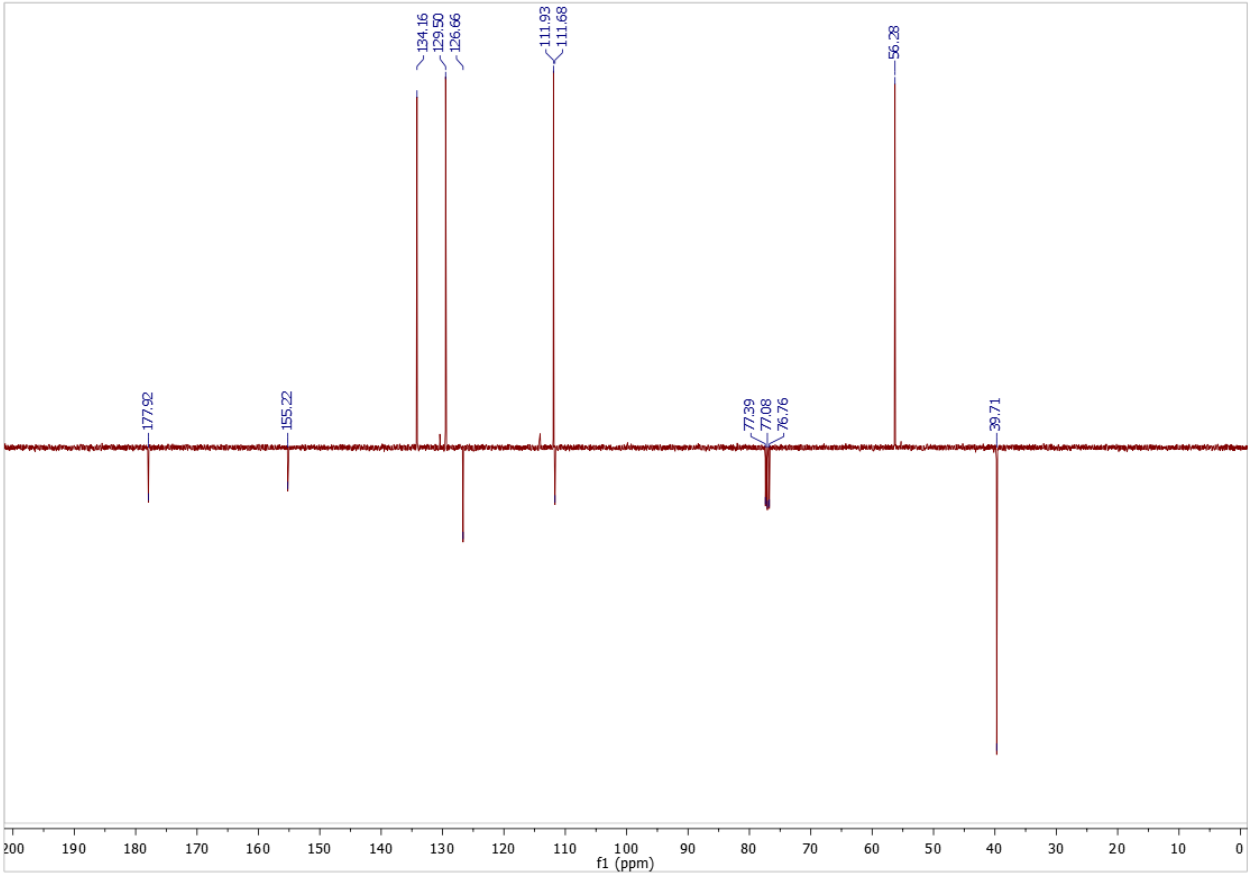

A. Several ^{1}H-NMR signals of the starting material are discernable in the ^{1}H-NMR and ^{13}C-NMR spectra. Identify and assign these signals. Using the ^{1}H-NMR spectrum calculate the approximate ratio of product to starting material.

B. Rationalize the ^{1}H-NMR chemical shifts of each ^{1}H-atom attached to the aromatic ring of the product (relative to the ^{1}H-atoms in benzene) using a series of resonance structures. Clearly state how the charge distribution depicted in the resonance structures rationalizes the chemical shift of the ^{1}H-atoms.

IX.

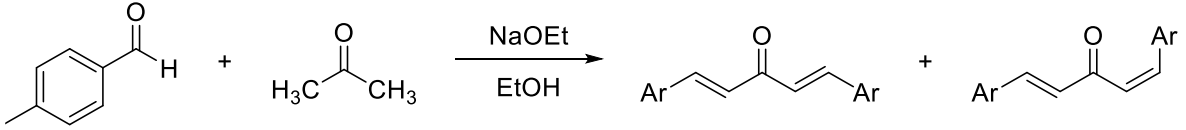

An aldol condensation used in the organic laboratory at Madison College produced the stereoisomeric product mixture shown below.

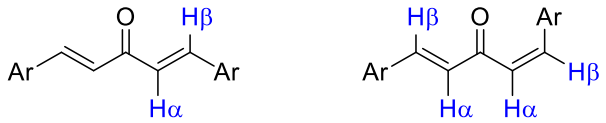

A. For each of the stereoisomers, estimate the expected coupling constant ($J_{\alpha\beta}$) for H_α - H_β for each of the molecules.

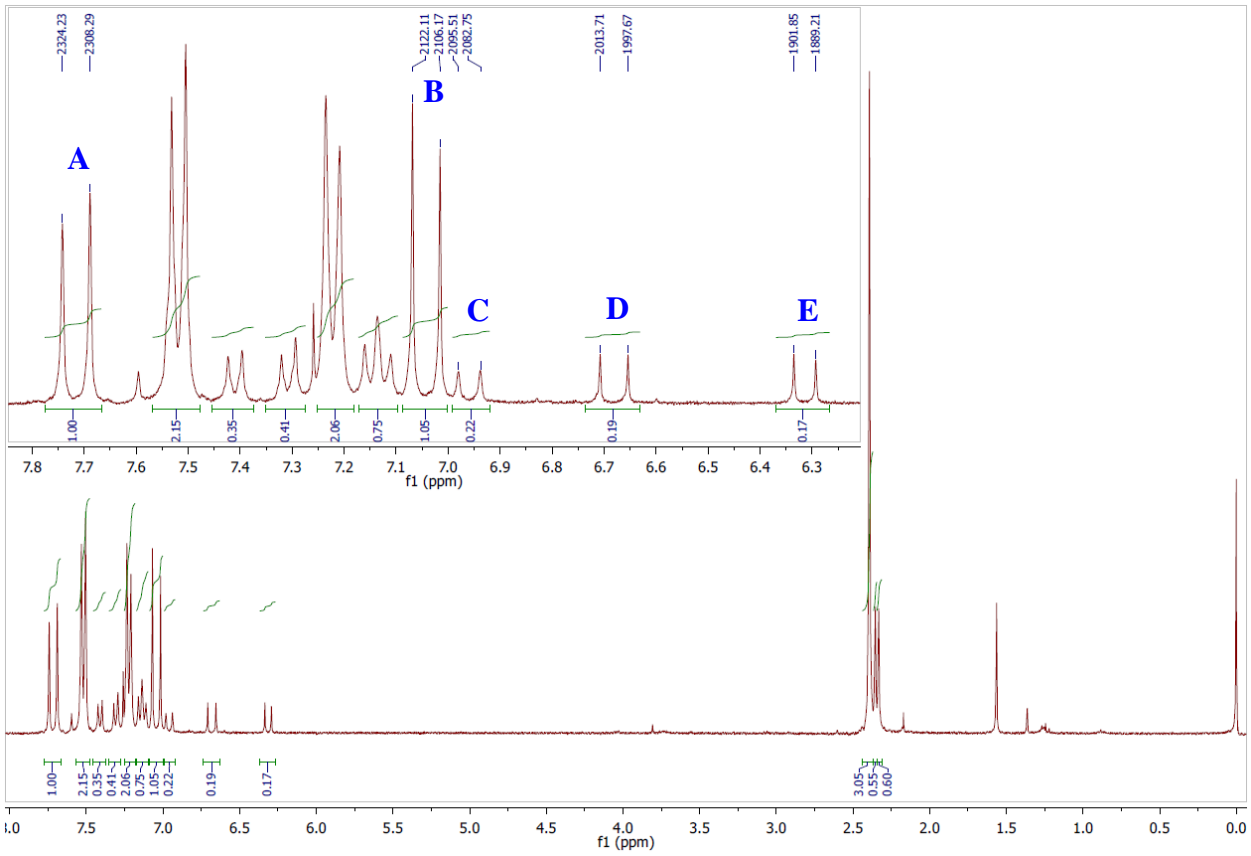

B. Unfortunately, only five of the six possible vinyl ^{1}H-atom signals (labeled A – E) are observable in the aromatic and vinyl regions of the product mixture. These integrals, however, are sufficient to determine the product ratio of this reaction. Use the coupling constants and integrals of the identified signals to estimate the product ratio. Use the most isolated signal integrals for each molecule.

X.

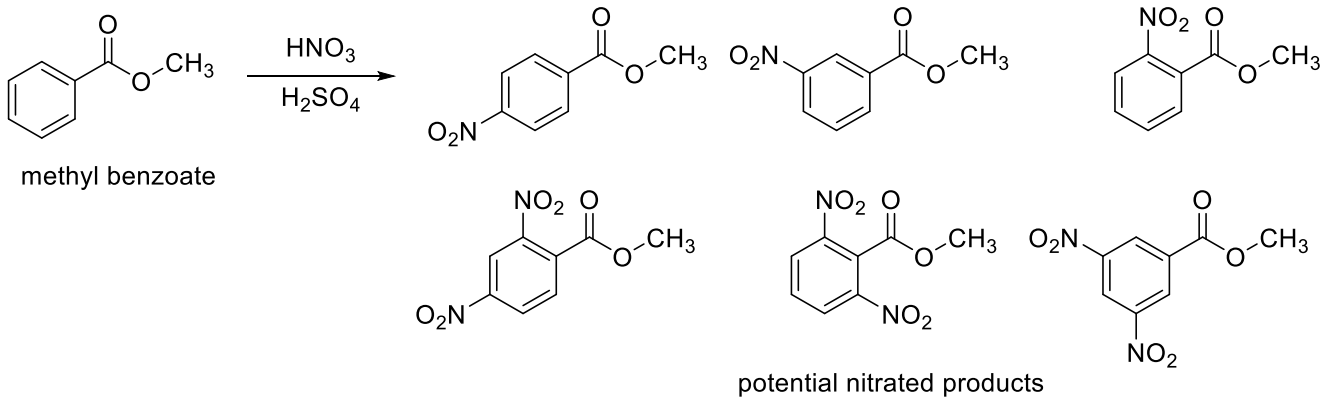

An electrophilic aromatic substitution, the sulfuric acid-catalyzed nitration of methyl benzoate, was carried out in the Organic Chemistry Bootcamp at UW-Waukesha. The spectra presented below are from authentic student samples. Analyze the spectra to understand the outcome of this reaction.

A. Estimate the ^{1}H-NMR chemical shifts of the ^{1}H-atoms in methyl benzoate by analysis of the π conjugation using a series of resonance structures and by empirical (Curphy-Morison) parameters.

B. Predict the expected fragmentation pattern of the molecular ion of methyl benzoate in an EI-Mass Spectrometer and provide a complete electron-pushing mechanism.

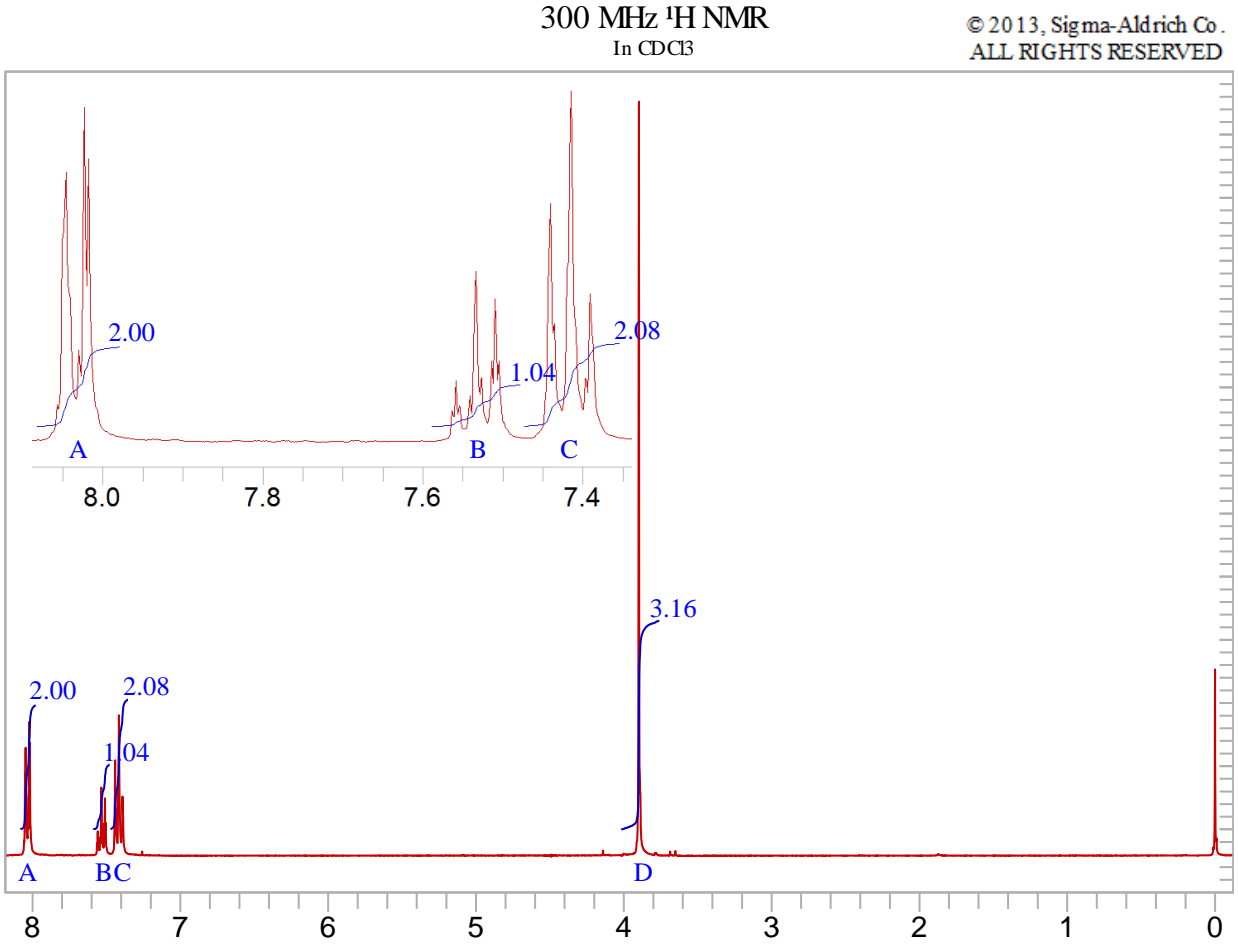

C. The authentic ^{1}H-NMR spectrum of methyl benzoate is provided below from the Aldrich database. Assign each of the signals to its corresponding ^{1}H-atom in methyl benzoate. Comment on how well the resonance structures and empirical parameters predicted the ^{1}H-NMR spectrum.

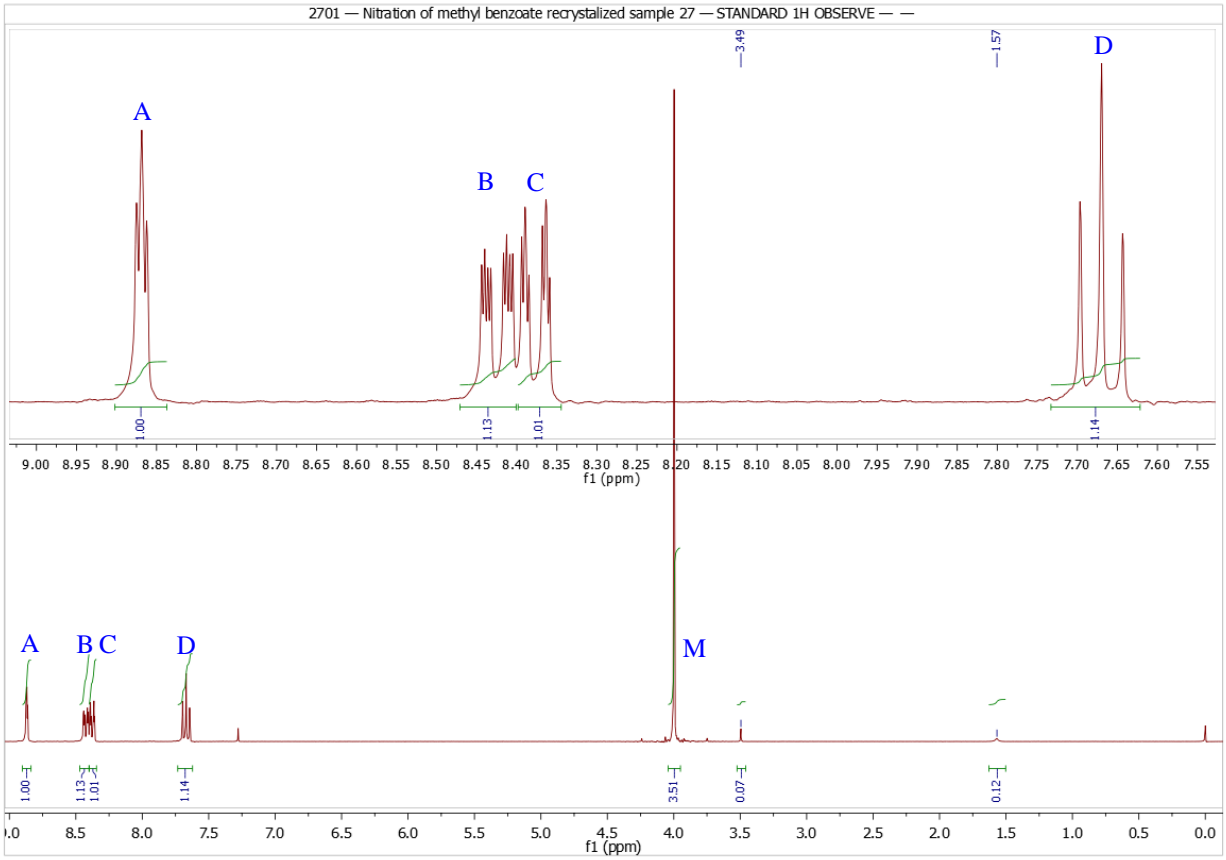

D. The major product of the EAS nitration of methyl benzoate was obtained after recrystallization in methanol; its ^{1}H-NMR spectrum is shown below.

i. Assign the methanol, $CHCl_3$ and TMS signals.

ii. Determine the major product of the reaction and assign each of the ^{1}H-NMR signals to its corresponding ^{1}H-atom(s) in the major product.

iii. Justify the assignments with use of empirical (Curphy-Morrison) parameters.

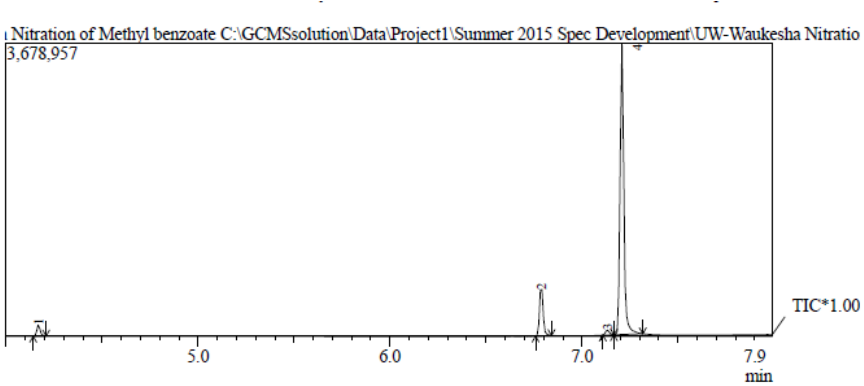

E. Prior to recrystallization, the crude product mixture was analyzed by GC-MS and the data are presented below. Determine the identity of the components of the mixture responsible for GC trace peaks 1 and 4. Provide a fragmentation mechanism to rationalize the major signals observed in the EI-Mass spectrum of component 4.

Peak Report TIC

Peak#	R.Time	Area	Area%
1	4.168	173248	2.86
2	6.788	812211	13.43
3	7.133	89836	1.48
4	7.208	4974322	82.23
		6049617	100.00

Spectrum

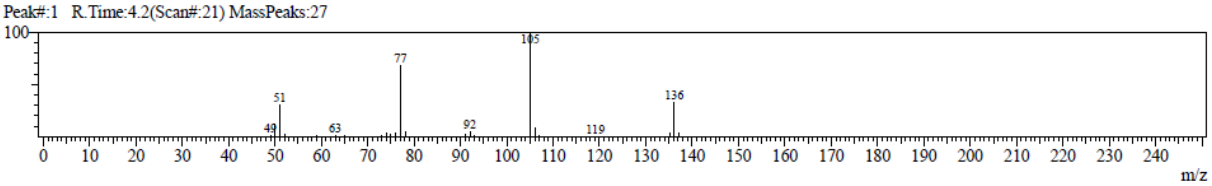

Spectrum

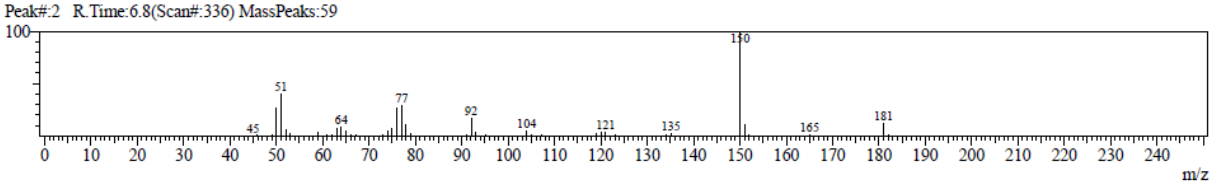

Spectrum

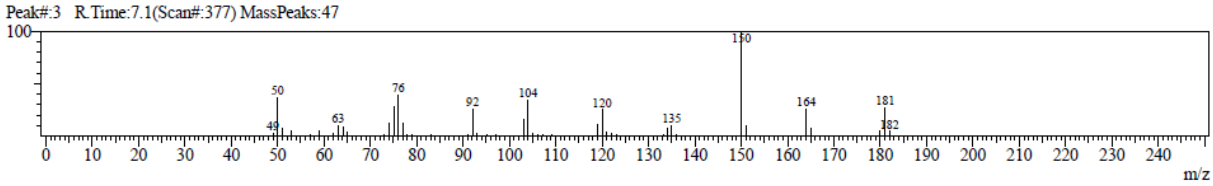

Spectrum

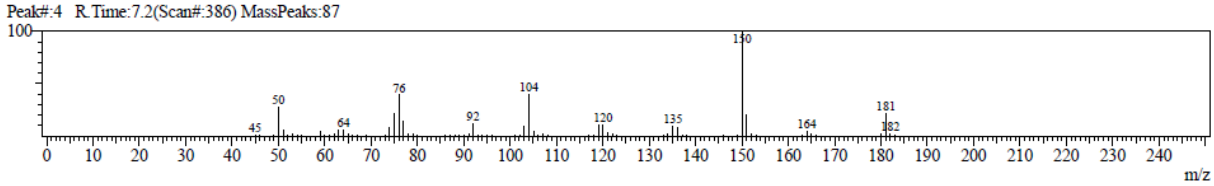

F. Based upon their EI-Mass spectra, propose the identity of the components of the mixture responsible for the GC trace peaks 2 and 3. Use Curphy-Morrison parameters to predict the ^{1}H-NMR chemical shift of each of the ^{1}H-atoms in the proposed components 2 and 3. From the GC-MS alone, it is not possible for you to distinguish between these two components.

G. Use the GC-trace to determine the ratio of components in the product mixture in order of relative abundance in the form of X:Y:Z:1.

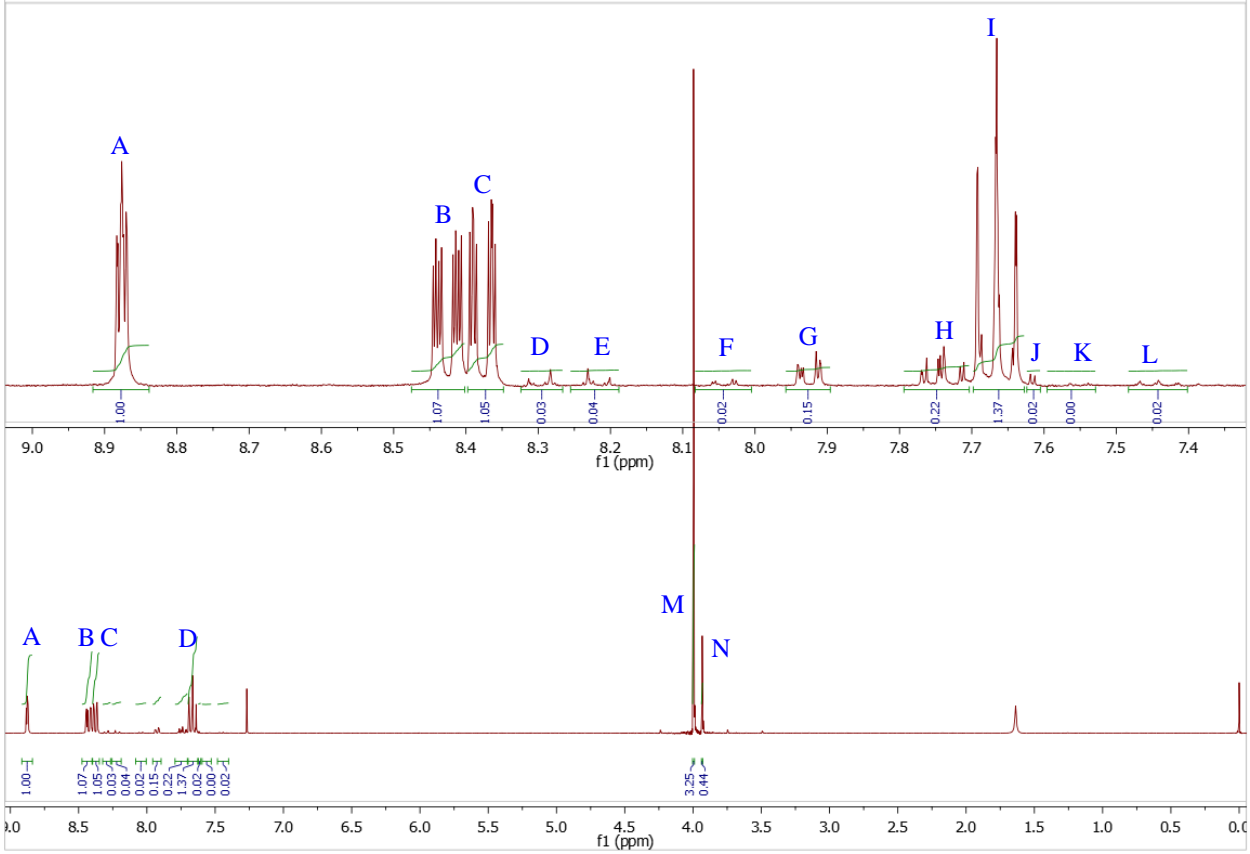

H. The ^{1}H-NMR spectrum of the crude mixture is shown below. Assign the ^{1}H-atoms for all of the integrated signals in the aromatic region of the ^{1}H-NMR spectrum.

I. Based upon the experimental data, comment on the regioselectivity of the nitration of methyl benzoate. Which product(s) are favored and which are disfavored?

J. The Curphy-Morrison predictions of the ^{1}H-NMR chemical shifts of which component matches the most poorly to its experimental spectrum? Explain why the parameters do not predict the ^{1}H-NMR chemical shifts of the ^{1}H-atoms in this molecule to the same degree of accuracy as in the other molecules.